Date: _____

Name: _____

SCORE

Telling Time

What time is it? Write the time using o'clock or half past.

1)

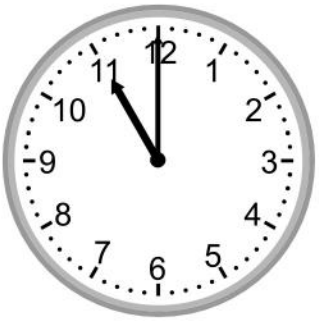

_____

2)

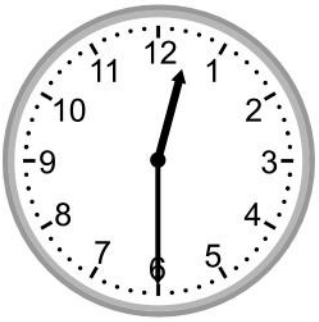

_____

3)

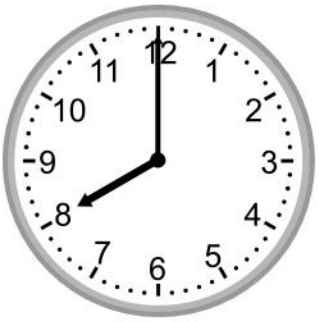

_____

4)

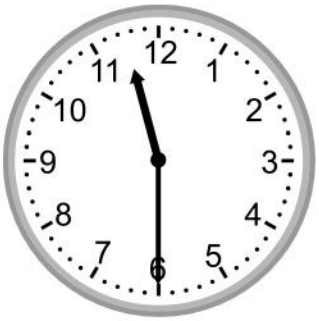

_____

5)

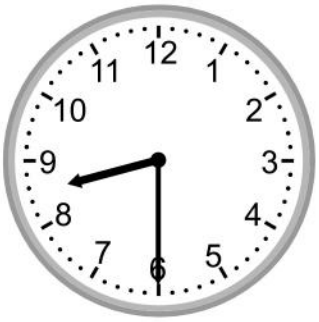

_____

6)

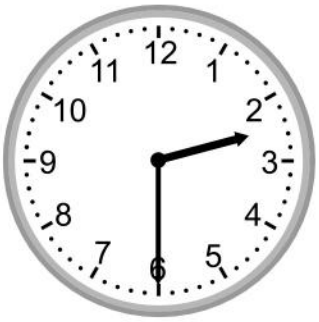

_____

© Golden Kids Learning.com

Date: _____

Name: _____

SCORE

Telling Time

What time is it? Write the time using o'clock or half past.

1)

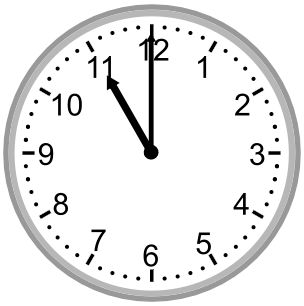

11 o'clock

2)

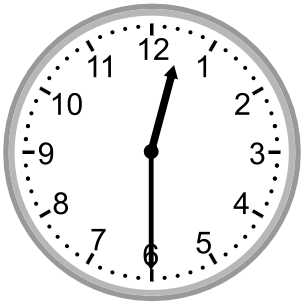

Half past 12

3)

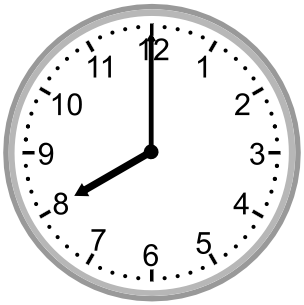

8 o'clock

4)

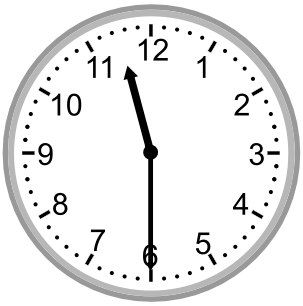

Half past 11

5)

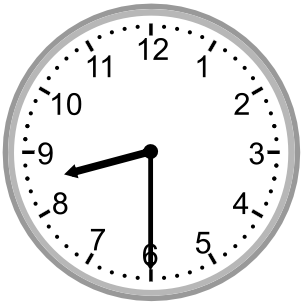

Half past 8

6)

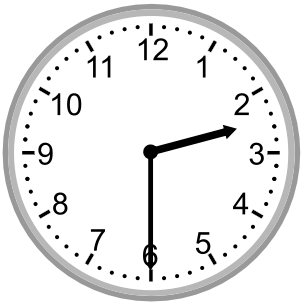

Half past 2

© Golden Kids Learning.com