Date: _____

Name: _____

SCORE

Telling Time

What time is it? Write the time using o'clock or half past.

1)

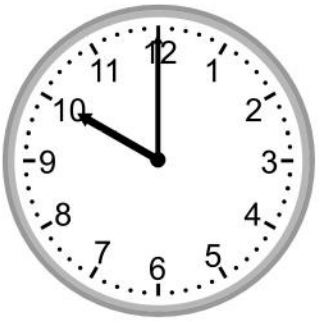

_____

2)

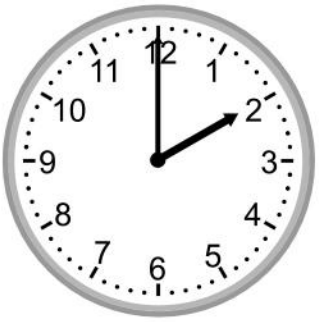

_____

3)

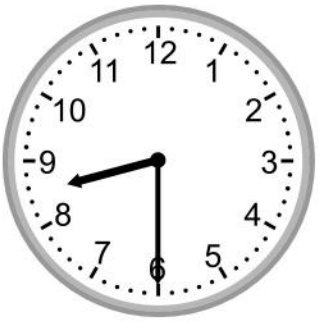

_____

4)

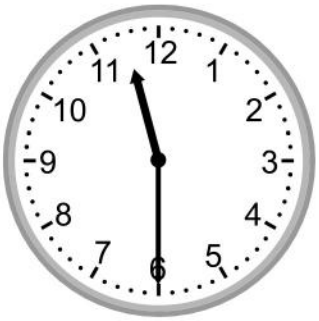

_____

5)

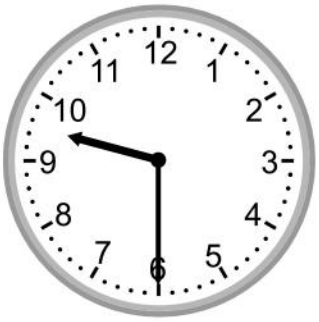

_____

6)

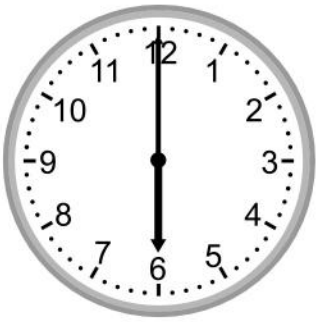

_____

© Golden Kids Learning.com

Date: _____

Name: _____

SCORE

Telling Time

What time is it? Write the time using o'clock or half past.

1)

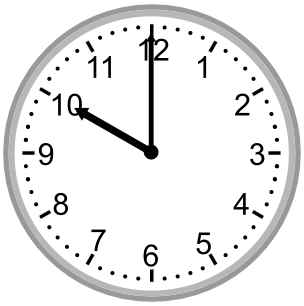

10 o'clock

2)

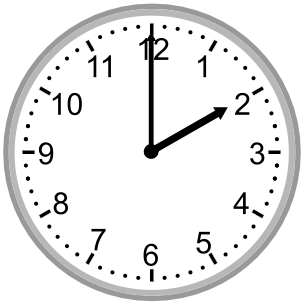

2 o'clock

3)

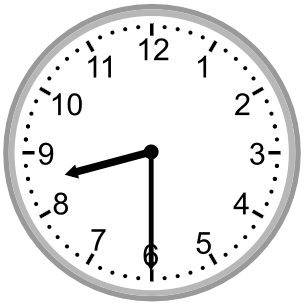

Half past 8

4)

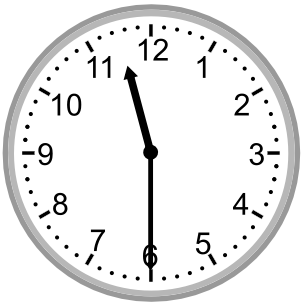

Half past 11

5)

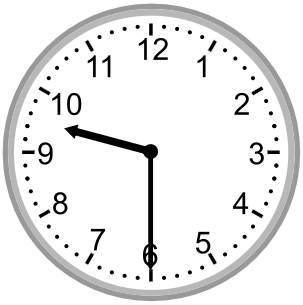

Half past 9

6)

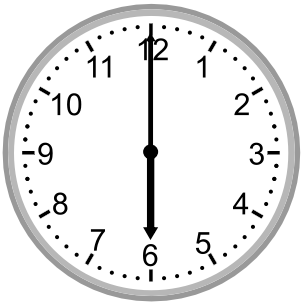

6 o'clock

© Golden Kids Learning.com