Date: _____

Name: _____

SCORE

Telling Time

What time is it? Write the time using o'clock.

1)

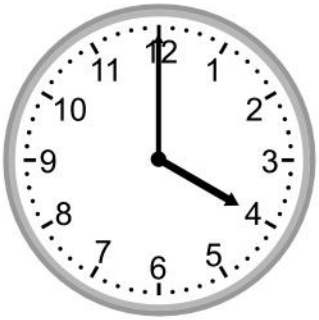

_____

2)

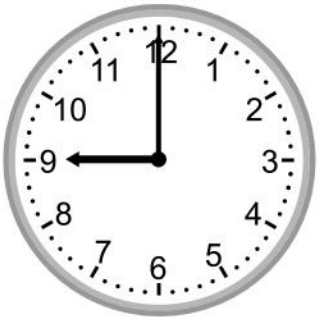

_____

3)

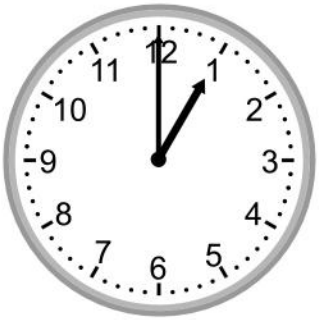

_____

4)

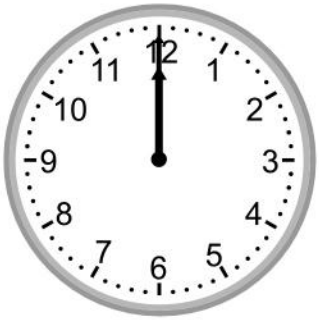

_____

5)

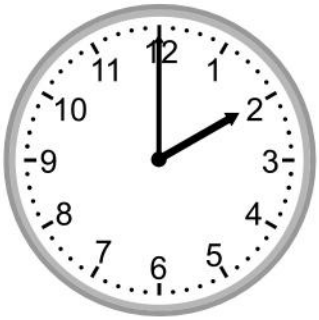

_____

6)

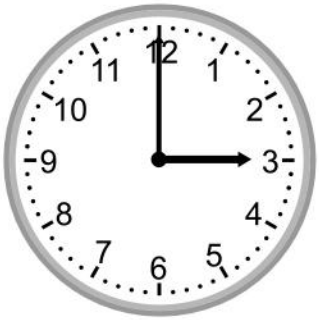

_____

© Golden Kids Learning.com

Date: _____

Name: _____

SCORE

Telling Time

What time is it? Write the time using o'clock.

1)

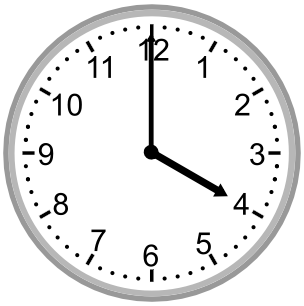

4 o'clock

2)

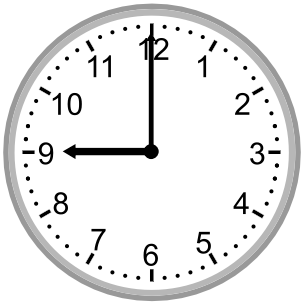

9 o'clock

3)

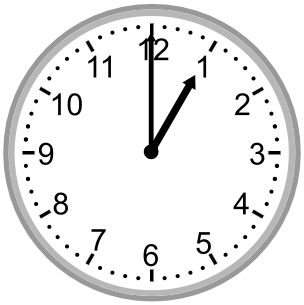

1 o'clock

4)

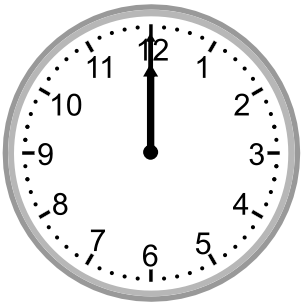

12 o'clock

5)

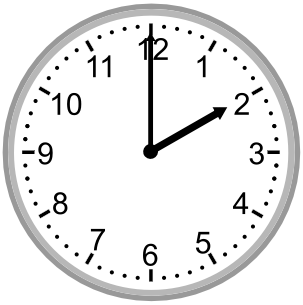

2 o'clock

6)

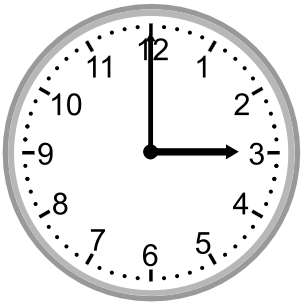

3 o'clock

© Golden Kids Learning.com