Name: _____

Subtraction : Cross out the images and find the answer

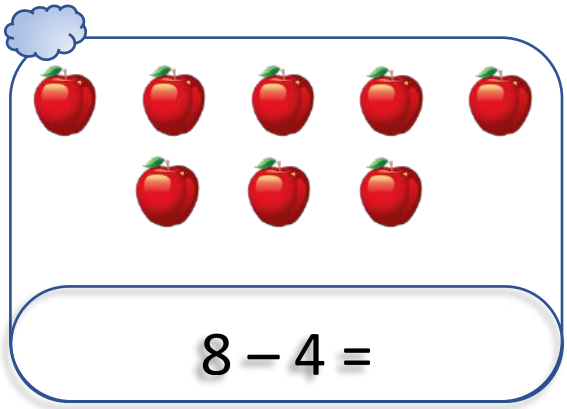

8 – 4 =

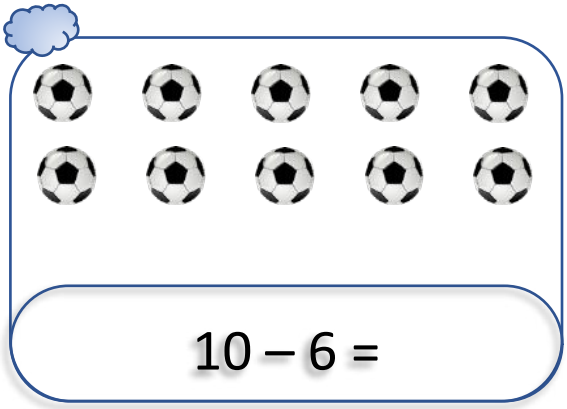

10 – 6 =

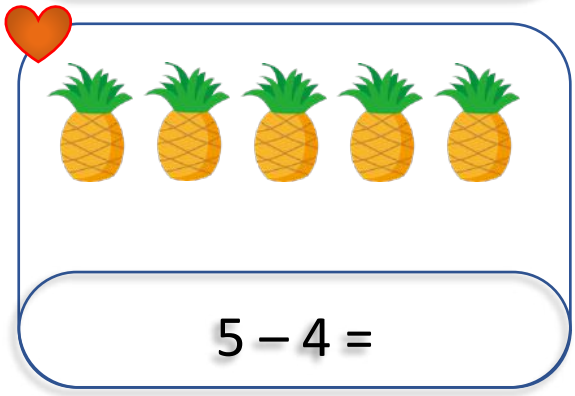

5 – 4 =

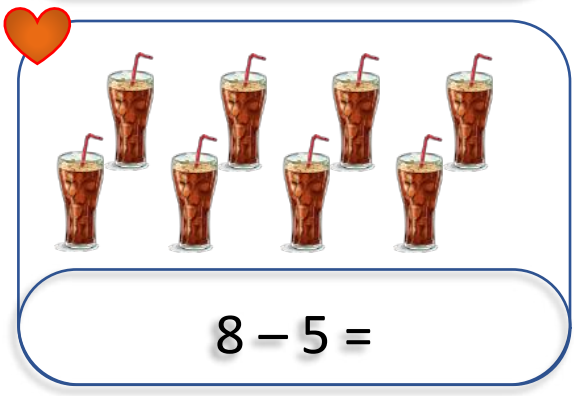

8 – 5 =

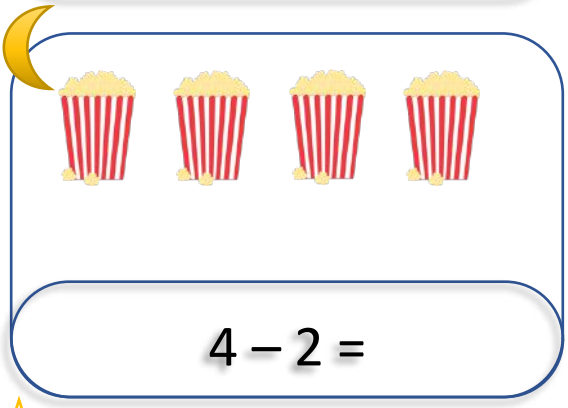

4 – 2 =

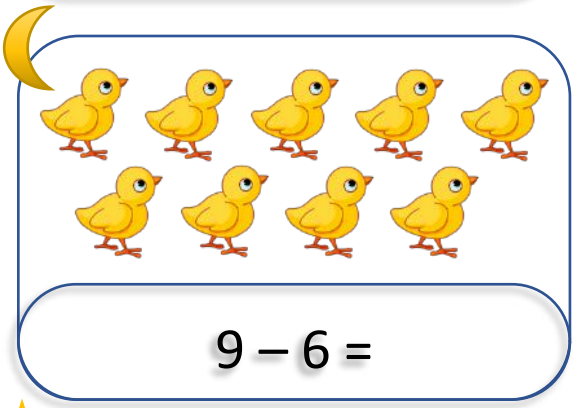

9 – 6 =

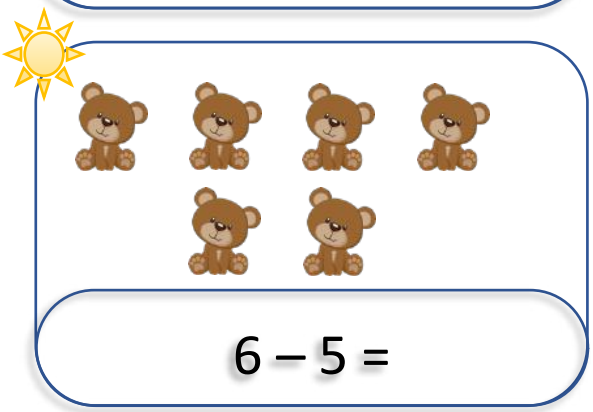

6 – 5 =

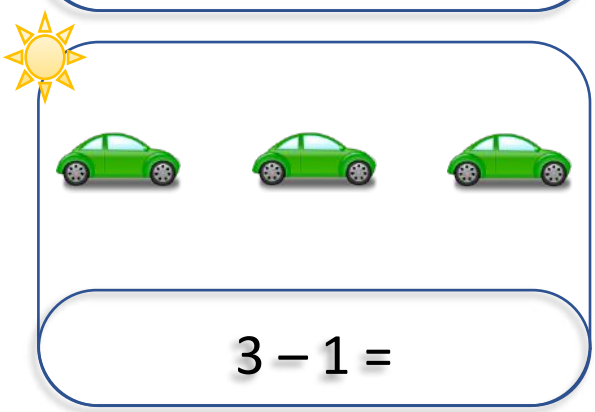

3 – 1 =

© Golden Kids Learning.com