Name: _____

Subtraction : Cross out the images and find the answer

7 - 6 = ___	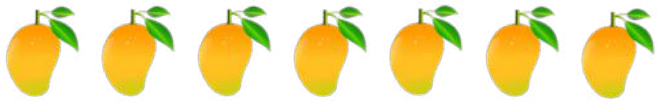
8 - 3 = ___	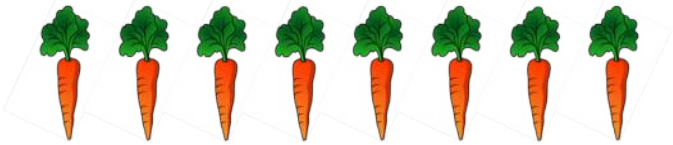
5 - 2 = ___	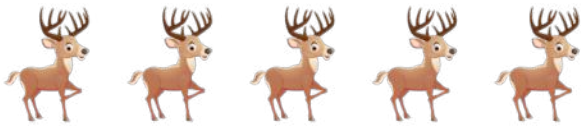
3 - 1 = ___	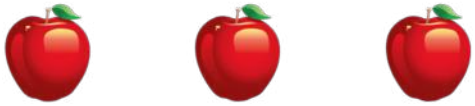
9 - 6 = ___	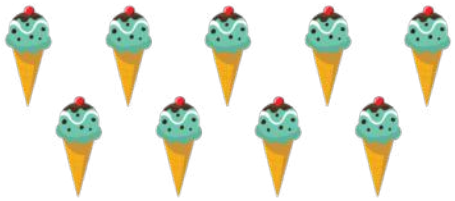
10 - 6= ___	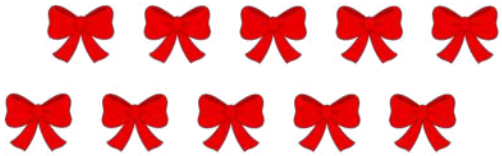
7 - 3 = ___	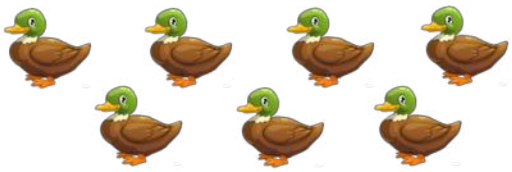

© Golden Kids Learning.com