Name: _____

◆ How many are there?
Count the pictures in each row and circle the correct number.

1. 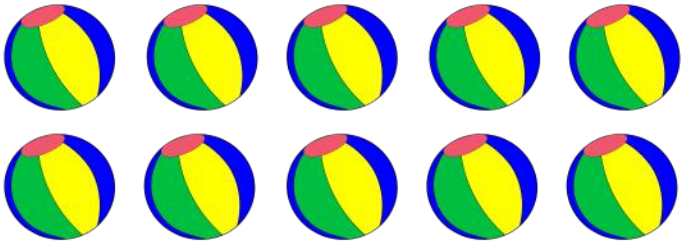	7	9	10
2. 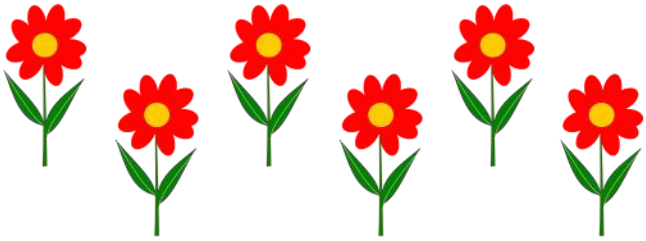	5	6	7
3. 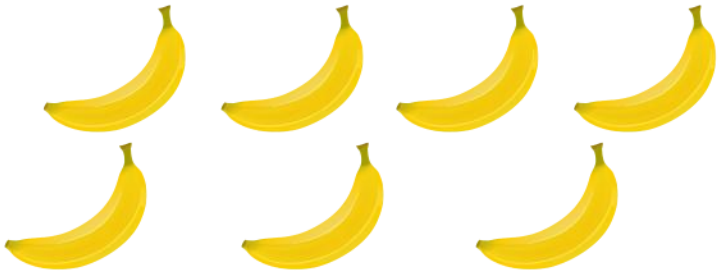	7	8	9
4. 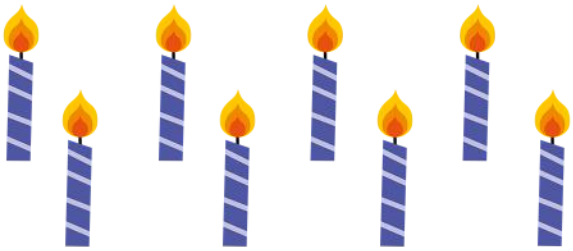	7	8	10
5. 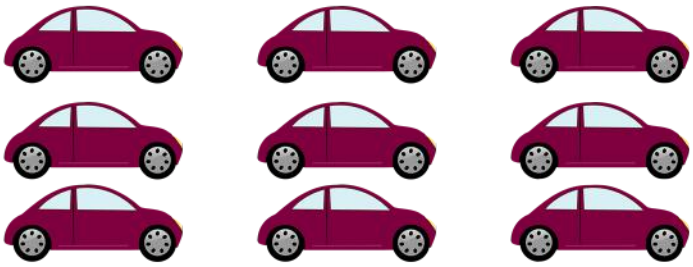	7	9	10

© Golden Kids Learning.com